Some Problems

Even fairly good students, when they have obtained the solution of the problem and written down neatly the argument, shut their books and look for something else.

Doing so, they miss an important and instructive phase of the work. …

A good teacher should understand and impress on his students the view that no problem whatever is completely exhausted.

George Polya

©2011 McQuain

Special Features

Common metaphors for problem solving:

- Moving forward
- Making progress

When you are stuck, how do you move forward?

Hints can help… if you can get one

How do you “give yourself” a hint?

Look for special features in the problem.

©2011 McQuain

Searching the Problem Space

```
      E A T
  + T H A T
  ---------
  A P P L E
```

Standard rules:

- Letters consistently map to numbers
- No leading zero (common use of numbers)
- The numbers must work to add up correctly

What is special here, to get us started?

©2011 McQuain

Another Example

```
  L E T S
+ W A V E
---------
L A T E R
```


©2011 McQuain

Another Crypt-Arithmetic Problem

```
  D O N A L D
+ G E R A L D
-------------
  R O B E R T
```


©2011 McQuain

Divison Problems

```
        xx8xx
xxx | xxxxxxxx
      xxx
        xxxx
        xxx
          xxxx
          xxxx
```


©2011 McQuain

Sudoku Puzzles

		1				8	9	
	2	7			9		5	
		4		8	2			
	6		9	2		1	4	
				5				
	9	8		6	1		3	
			2	1		4		
	1		7			3	6	
	7	9				2		

©2011 McQuain

Special Cases

A man leaves his camp by traveling due north for 1 mile. He then makes a right turn (90 degrees) and travels due east for 1 mile. He makes another right turn and travels dues south for 1 mile and finds himself precisely at the point he departed from, that is, back at his campsite. Where is the campsite located (or where on earth could such a sequence of events take place)?

©2011 McQuain

Go to Extremes

Manipulate the problem space

Look at extreme limits of the problem space.

©2011 McQuain

Example

Two flagpoles are standing, each 100 feet tall. A 150-foot rope is strung from the top of one of the flagpoles to the top of the other and hangs freely between them. The lowest point of the rope is 25 feet above the ground. How far apart are the two flagpoles?

Hint: Start by drawing pictures.

©2011 McQuain

Example

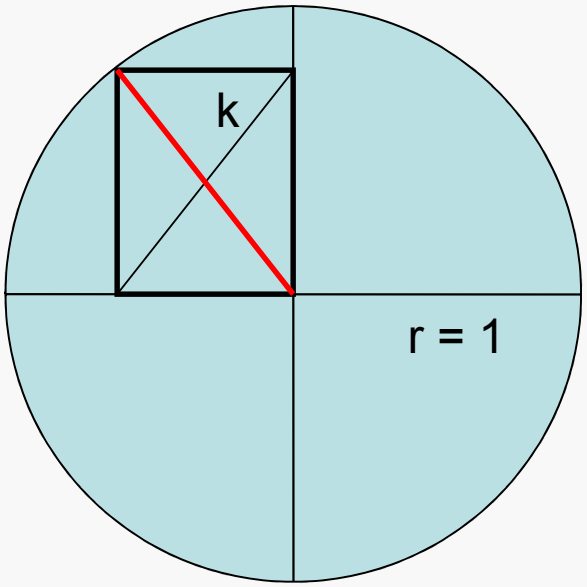

What is the length of k?

Important fact: k remains the same no matter what rectangle is inscribed.

©2011 McQuain

Example

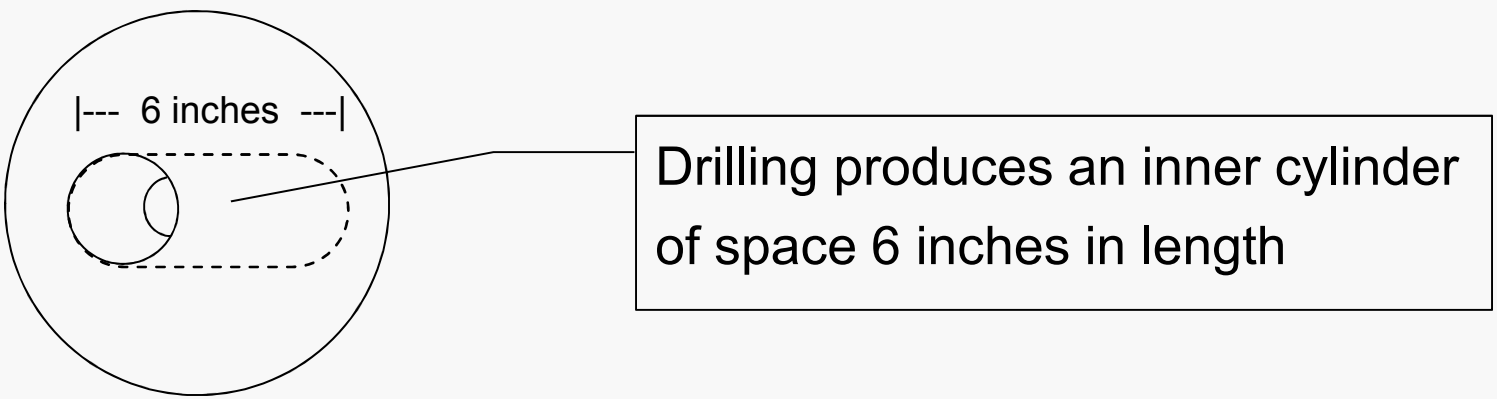

You have a large, solid sphere of gold. A cylinder of space is "bored" through the center of this sphere, producing a ring. The length of that cylindrical line is 6 inches. You want to know how much gold you have left in the ring. Specifically, what is the volume of the ring?

Note: for any sphere,

$$V = \pi D^3/6.$$

©2011 McQuain

Simplify the Problem…

Take a number of several digits (say 7 or 8 digits). Reverse it and calculate the difference. Now if you tell me all but one of the digits in the answer (in any order), I can tell you the missing digit.

How can you go about figuring out the method?

- You can try some examples and look for a pattern.
- But if you do it on big numbers, it will be hard to figure out.

©2011 McQuain

Chessboard Problem

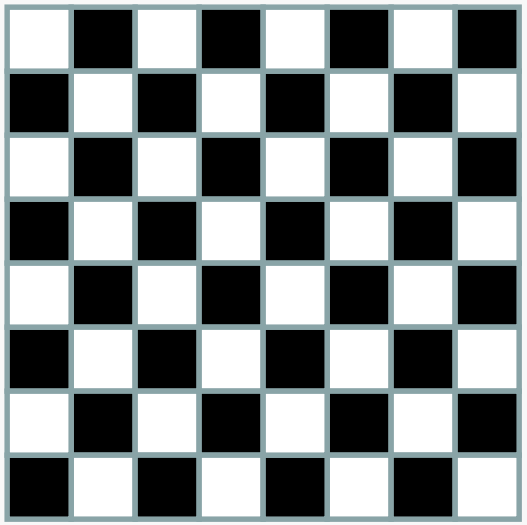

A domino covers two squares of a chessboard.

1. Can a chessboard be covered by dominos without any dominos sticking out?
2. Now, cut off the upper-left and lower-right corners of the chessboard. Can it still be covered by dominos completely?

©2011 McQuain

Visualization

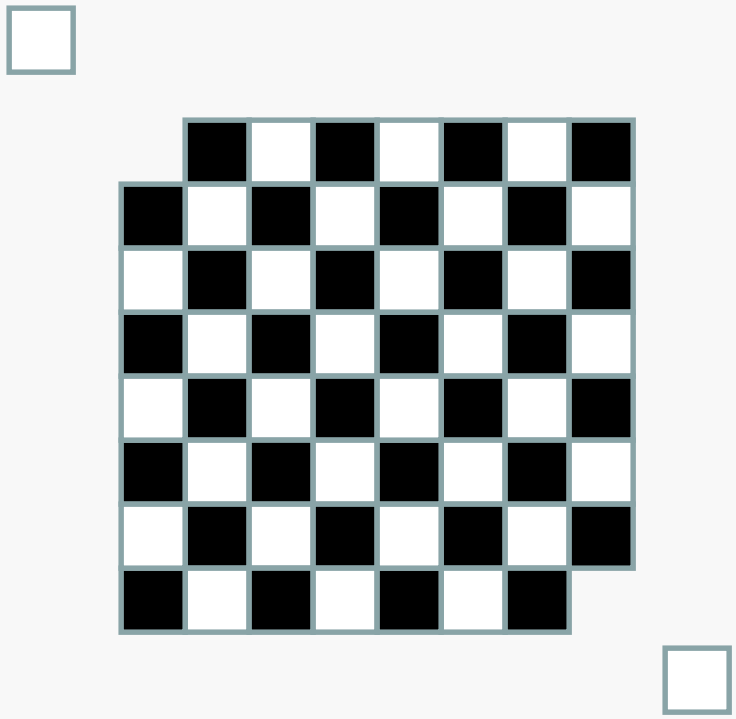

©2011 McQuain

Simplify

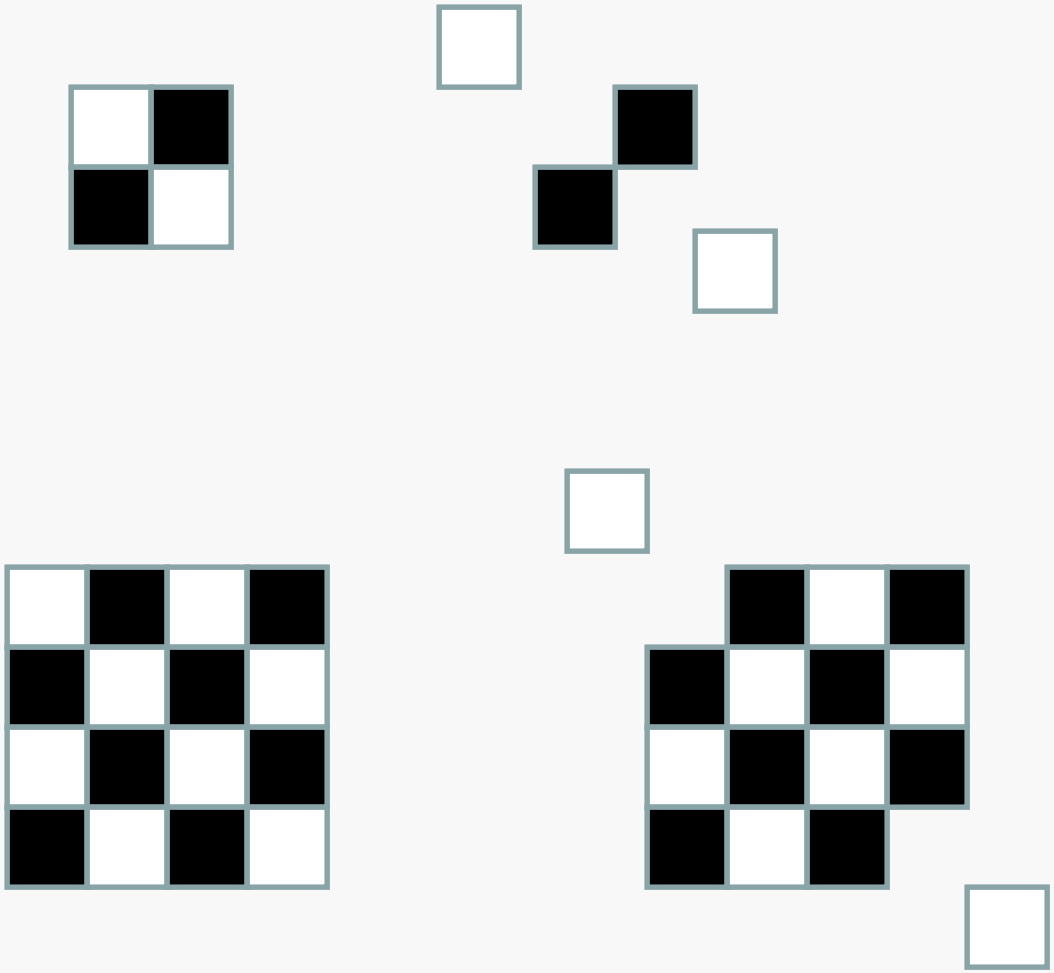

©2011 McQuain

Find the Diagonal

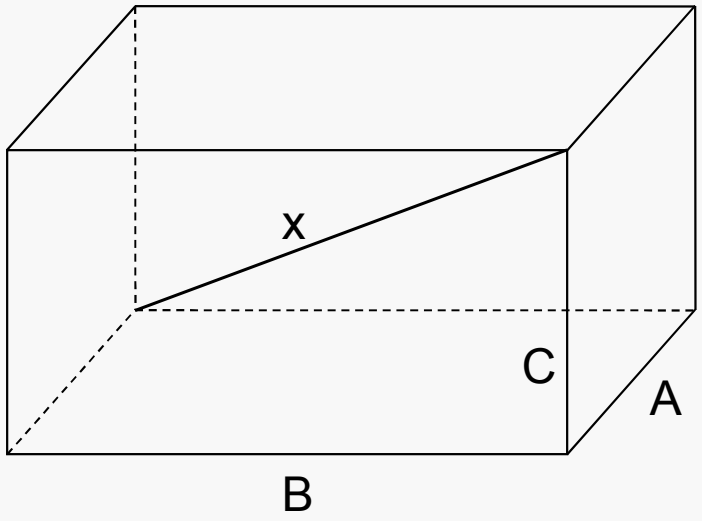

You are given A, B, C. Calculate X.

What is the simpler problem?

How does it relate?

©2011 McQuain

Coins 1

You have 24 coins that look alike. With the exception of one counterfeit, they are all made of gold and weigh exactly the same. The “bad” coin is either heavier or lighter than the others, you do not know which. You also have available an old-fashioned balance scale.

<u>In the worst case</u>, what is the minimum number of weighings you must make in order to locate the bad coin?

©2011 McQuain

Coins 2

You are given 10 stacks of what should be 10 gold pieces each. Each gold piece weighs two ounces. Unfortunately, one stack contains 10 counterfeits, each coin weighing only one ounce. You have a kitchen-type scale that reads out the weight of what is put on it.

The problem: determine the counterfeit stack with a <u>single</u> weighing.

©2011 McQuain