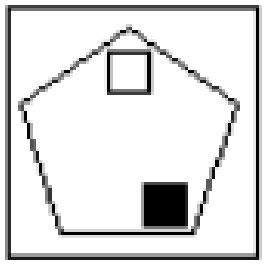

Which of the four figures on the right below is a rotated version of the figure on the left?

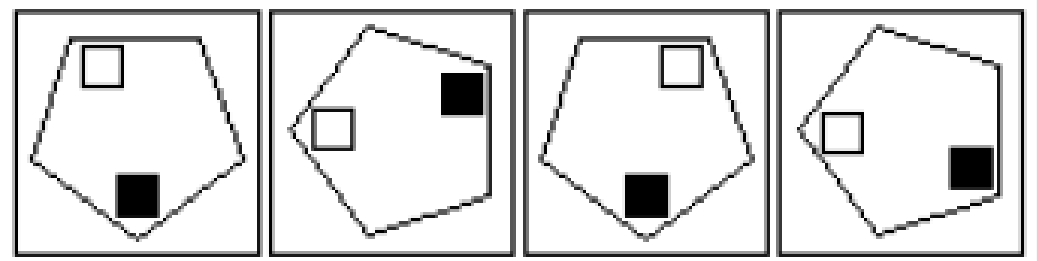

1 2 3 4

http://www.psychometric-success.com/

©2011 McQuain

Spatial Reasoning 2

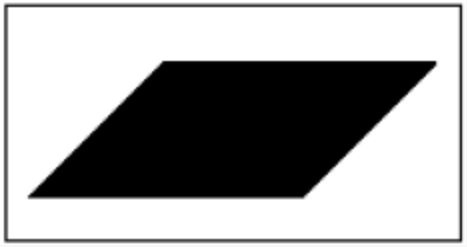

Below, there are four sets of figures.

Which set can be used to form the figure at right?

Note: figures are NOT to scale.

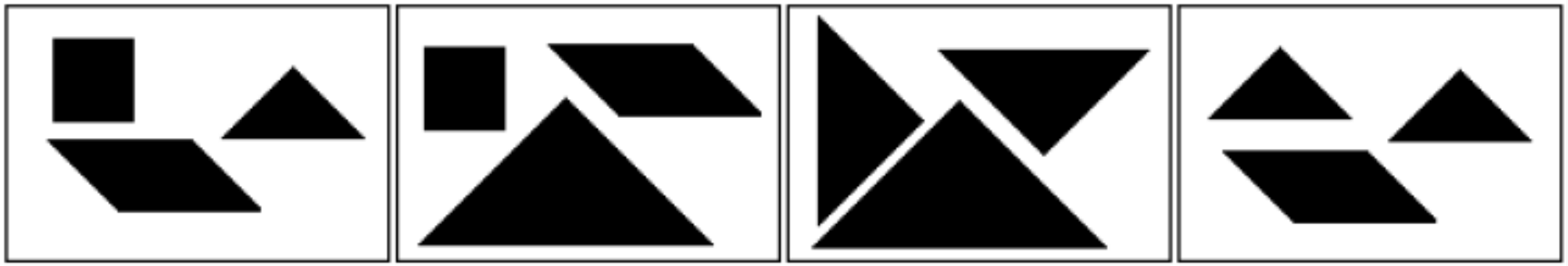

1 2 3 4

http://www.psychometric-success.com/

©2011 McQuain

Soln using #3

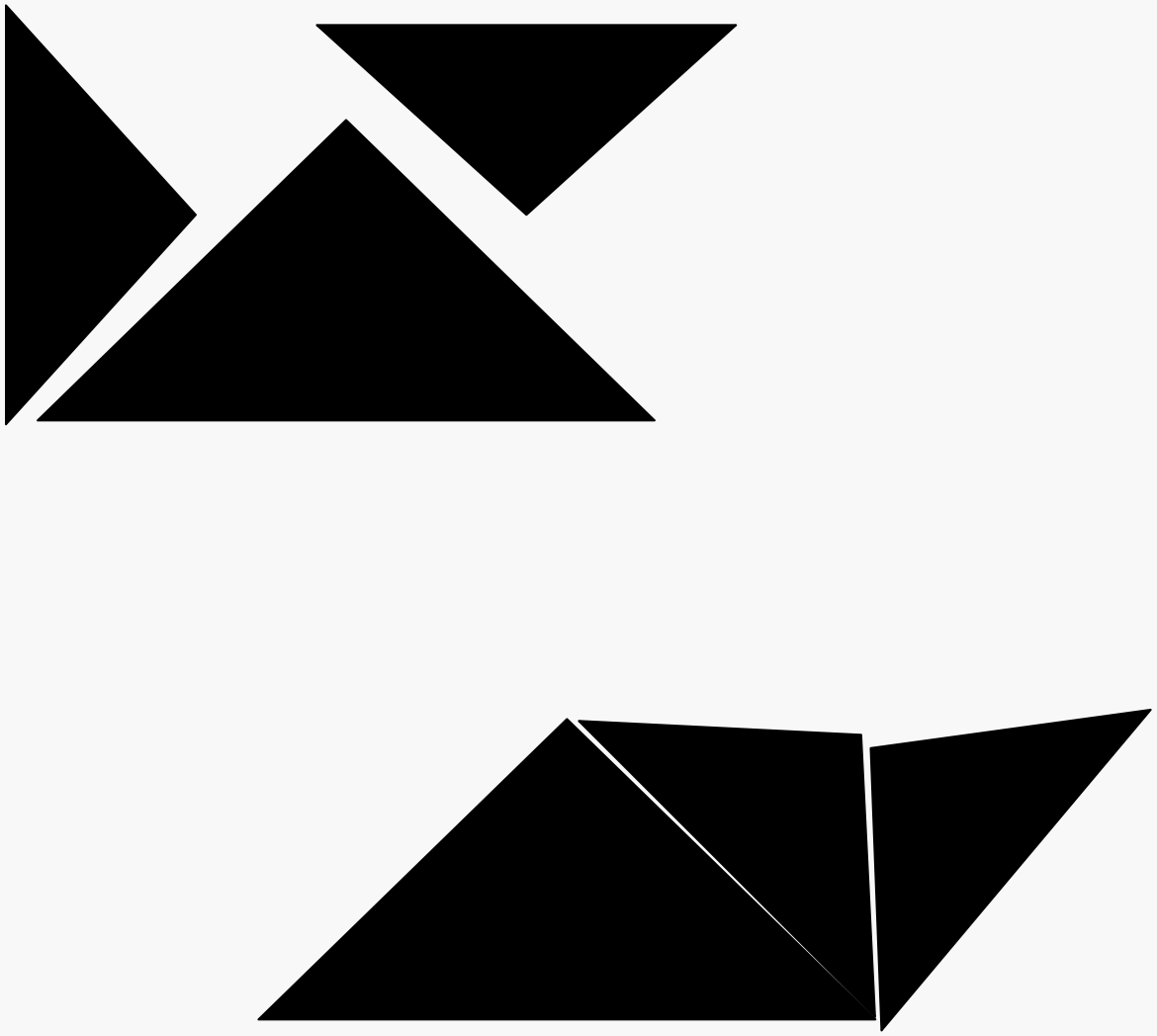

©2011 McQuain

Soln using #4

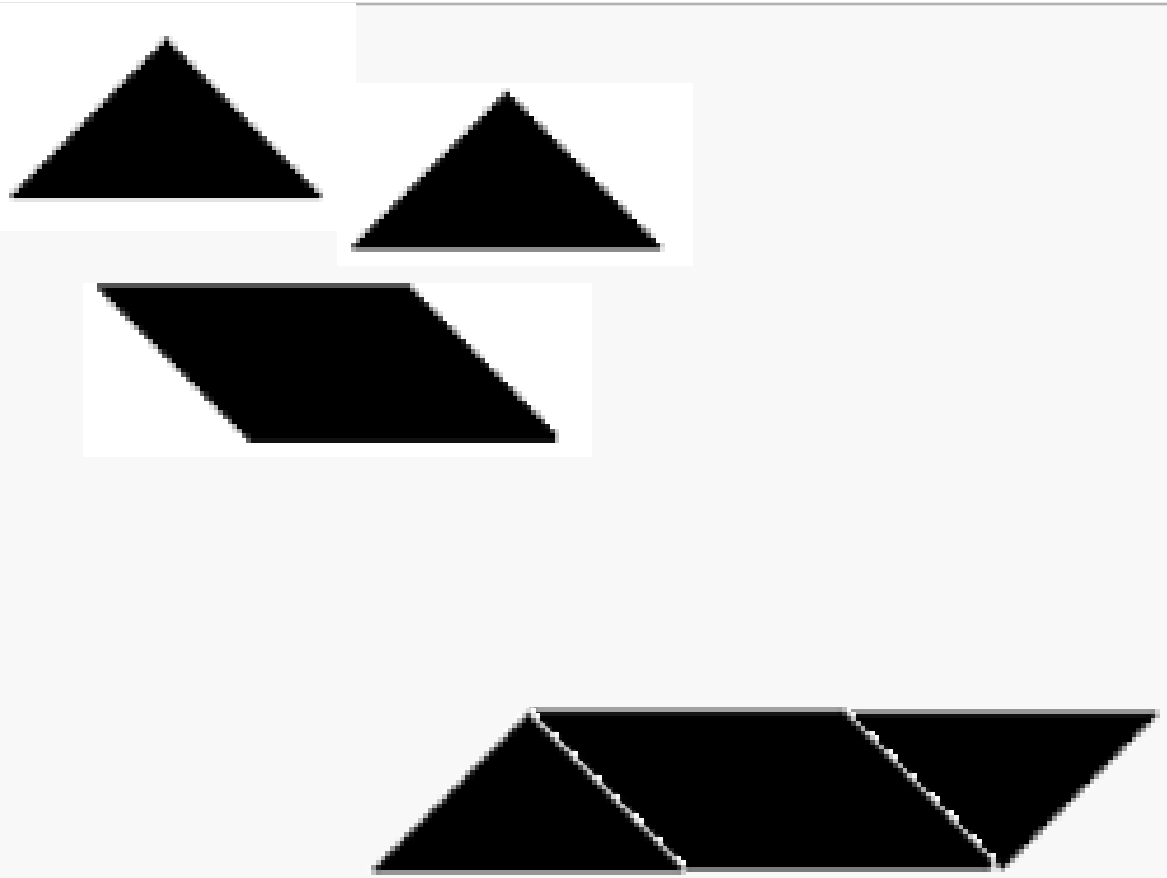

©2011 McQuain

Spatial Reasoning 3

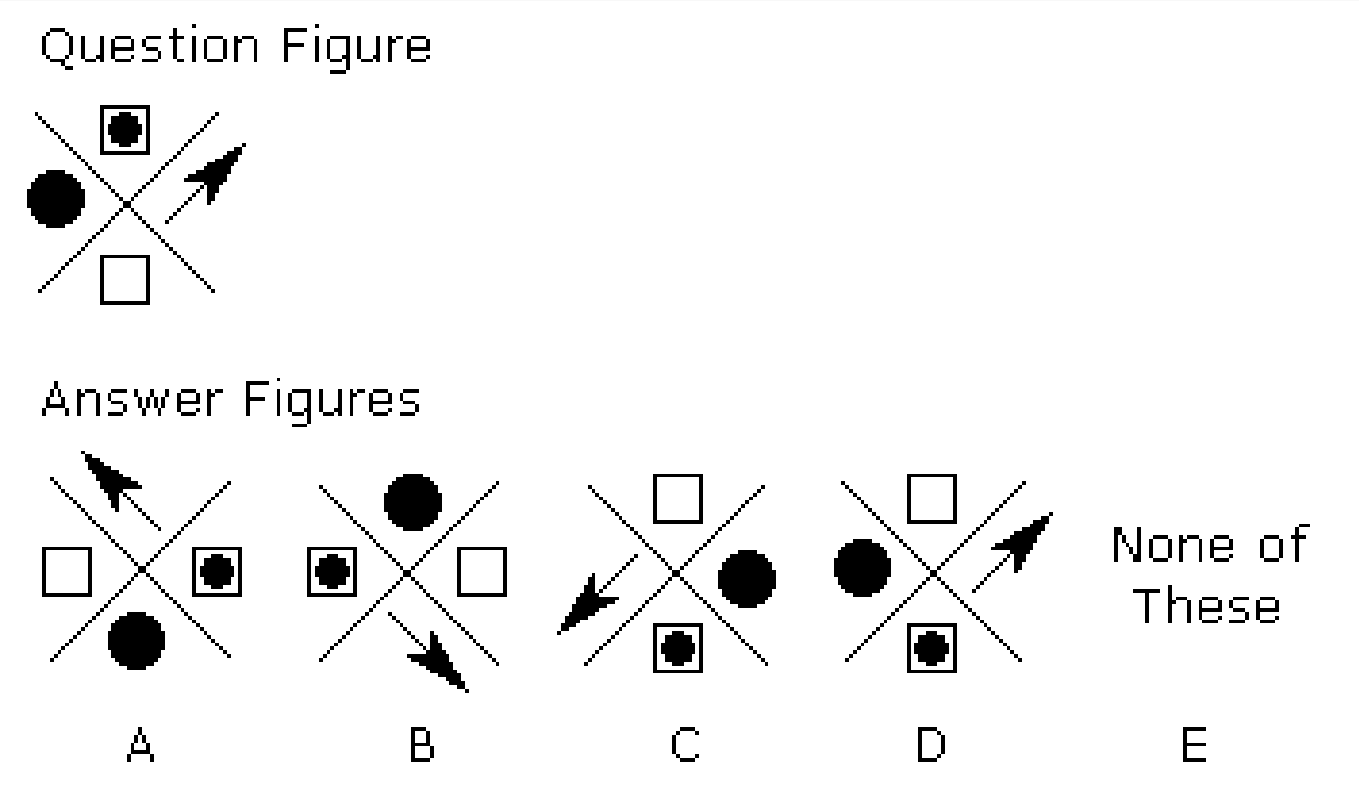

Which answer figure is a rotation of the question figure?

http://www.psychometric-success.com/

©2011 McQuain

Spatial Reasoning 4

Below, there are four figures.

Which figure can be folded to form the cube at right?

Note: figures are NOT to scale.

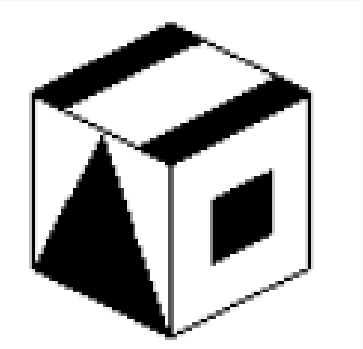

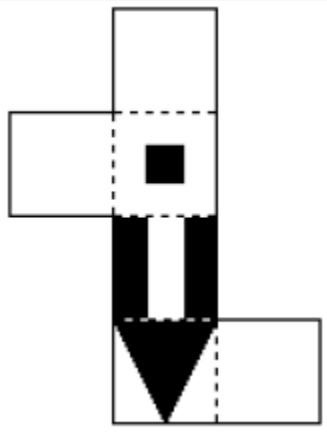

1

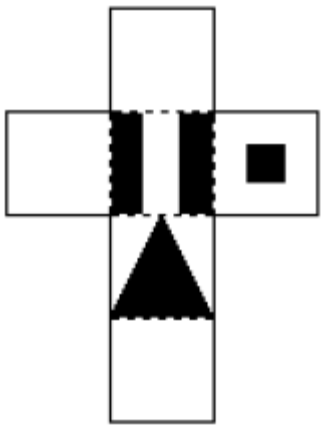

2

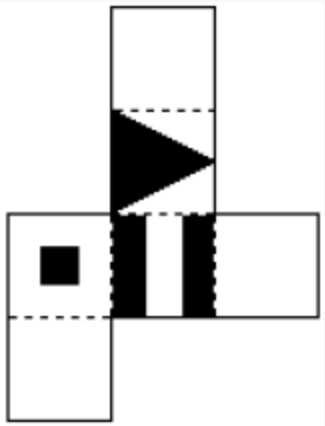

3

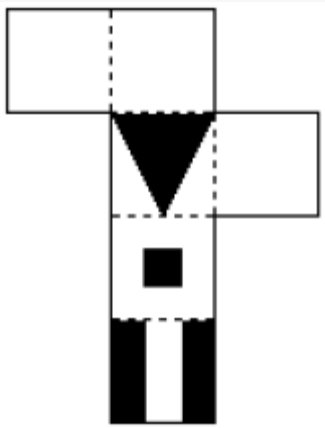

4

http://www.psychometric-success.com/

©2011 McQuain

Spatial Reasoning 5

Below, there are four figures.

Which figure can be folded to form the cube at right?

Note: figures are NOT to scale.

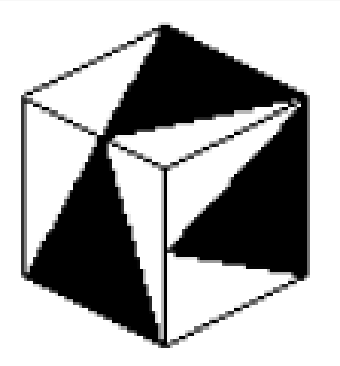

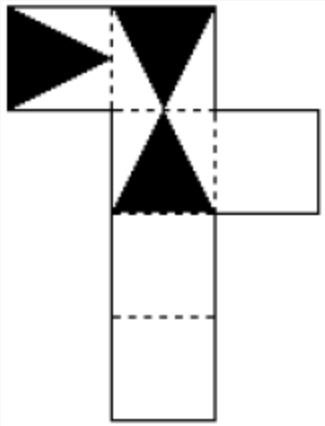

1

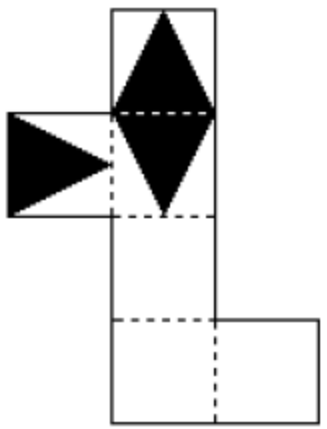

2

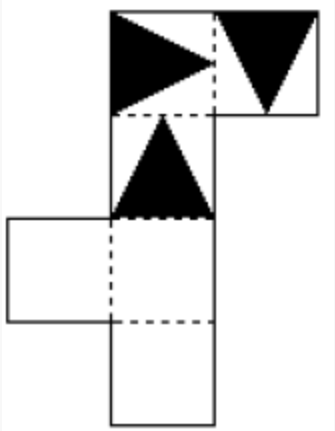

3

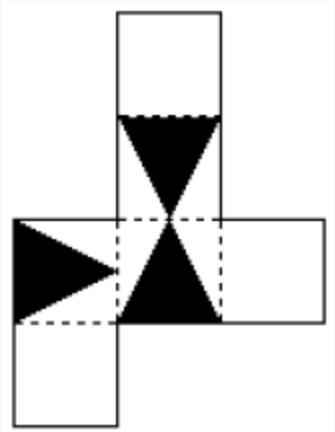

4

http://www.psychometric-success.com/

©2011 McQuain

Spatial Reasoning 6

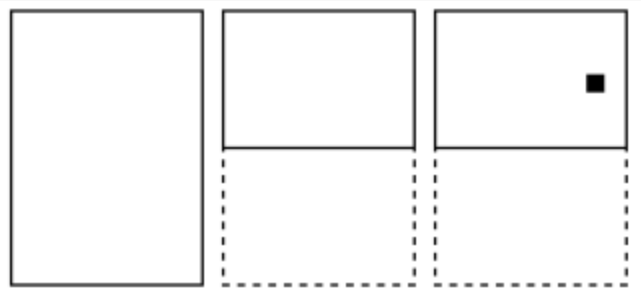

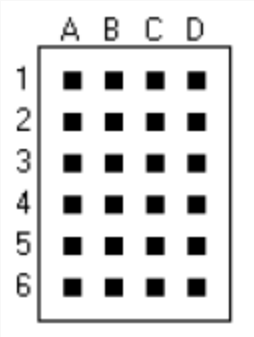

The drawings below show a sheet of paper which has been folded. The dashed lines indicate the whole sheet; each drawing represents a single fold. The black square shows where a hole was punched in the folded paper.

Where do the resulting holds appear when the sheet is unfolded?

http://www.psychometric-success.com/

©2011 McQuain

Spatial Reasoning 7

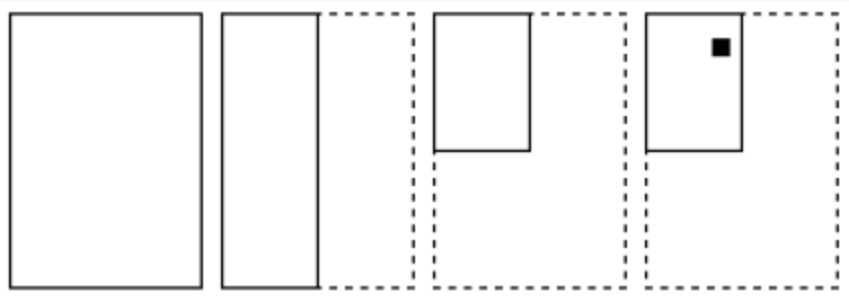

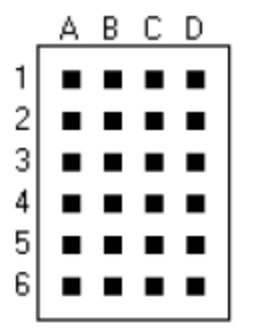

The drawings below show a sheet of paper which has been folded. The dashed lines indicate the whole sheet; each drawing represents a single fold. The black square shows where a hold was punched in the folded paper.

Where do the resulting holds appear when the sheet is unfolded?

http://www.psychometric-success.com/

©2011 McQuain